Name .....

Geometry
1.G.2
CCSS

My Homework

Lesson 5
Composite Shapes

Homework Helper

eHelp

Need help? connectED.mcgraw-hill.com

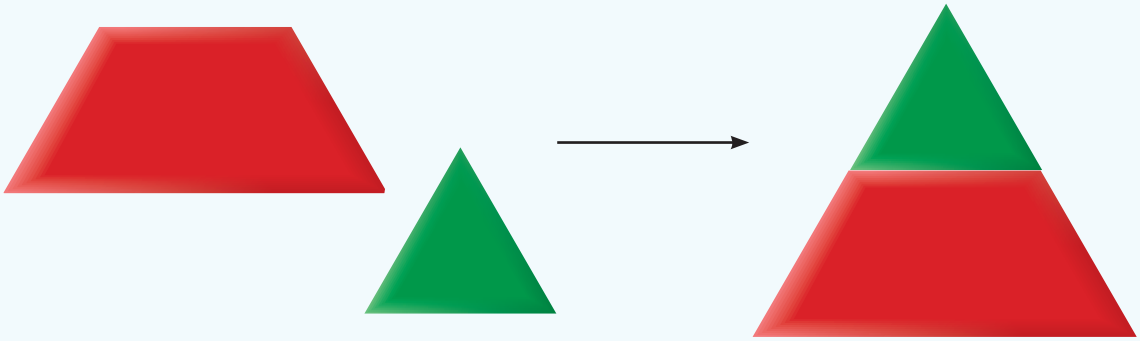

You can put shapes together to make a new shape.

Practice

Circle the two pattern blocks used to make each shape. Draw a line to show your model.

1.

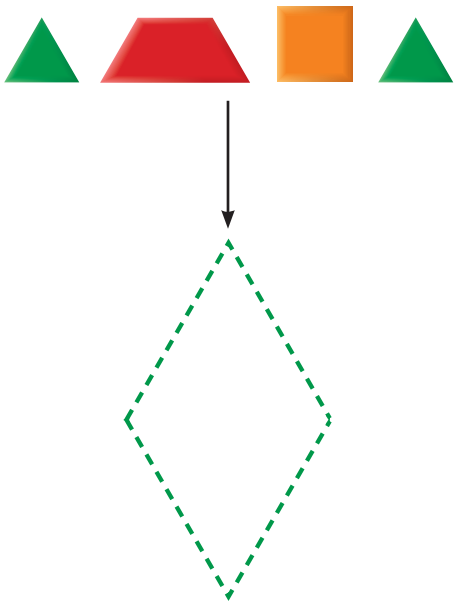

2.

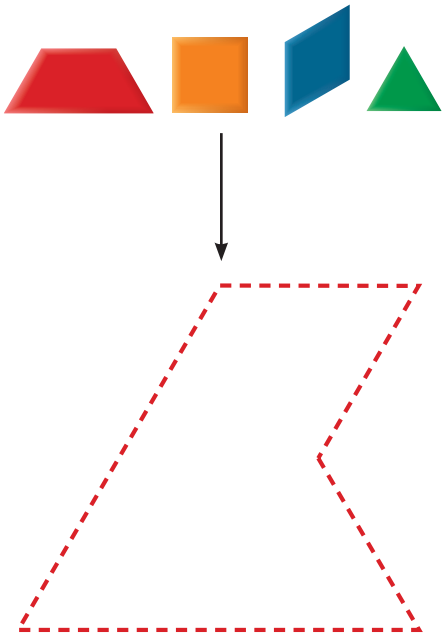

Copyright © The McGraw-Hill Companies, Inc.

Circle the two pattern blocks used to make each shape. Draw a line to show your model.

3.

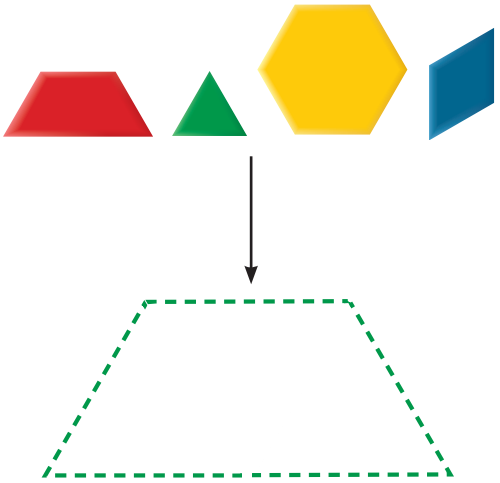

4.

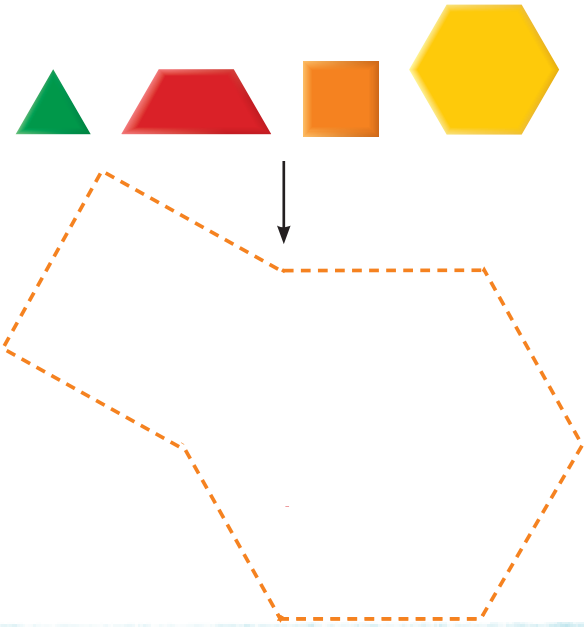

5. How many 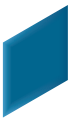 does it take to make 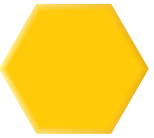 ?

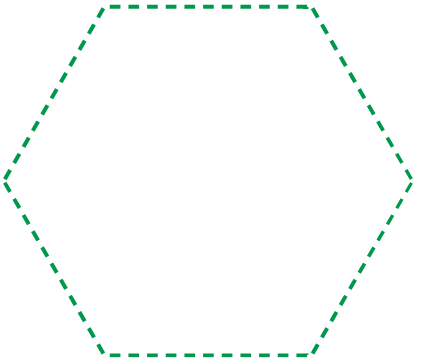

_____ 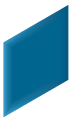

Test Practice

6. Elan put together the two shapes shown. What new shape did he make?

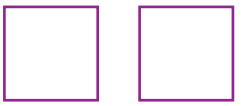

square ○ rectangle ○ triangle ○ trapezoid ○

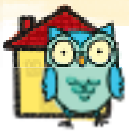

Math at Home Ask your child to tell you how to compose a rectangle using two other shapes.

Copyright © The McGraw-Hill Companies, Inc.