Vocabulary for Time

Check Understanding
Show an analog clock set to 1:00. Ask: *What time does the clock show?*

What You Need

- Recording Sheet

What You Do

1. Take turns. Pick a math term on the **Recording Sheet.**
2. Read the math term.
3. Draw a line to the picture.
4. Your partner checks your answer.

Example

half past

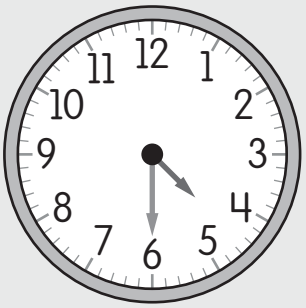

Half past is 30 minutes past the hour.

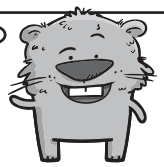

Go Further!

Take turns. Read a math term and have your partner draw a picture to match.

©Curriculum Associates, LLC
Copying permitted for classroom use.

Partner A _____

Partner B _____

Vocabulary for Time

Math Term	Picture
hour hand	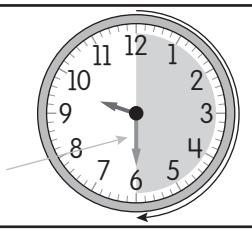
minute hand	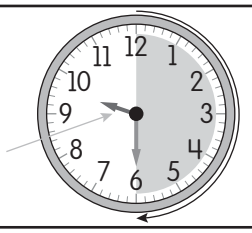
4 o'clock	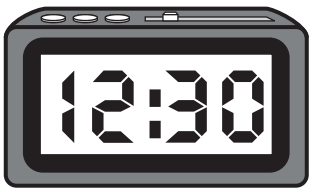
half past 4	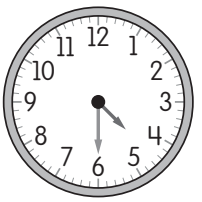
digital clock	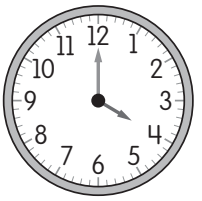

©Curriculum Associates, LLC
Copying permitted for classroom use.