Name : _____ Score : _____

Teacher : _____ Date : _____

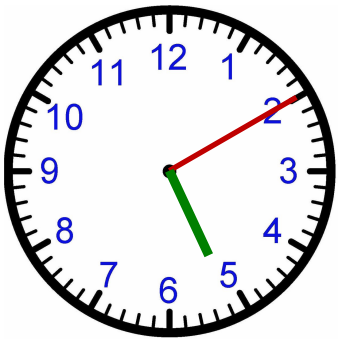

Clock A

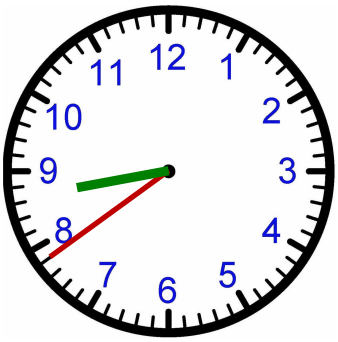

Clock B

What time is on Clock A ? _____

What time is on Clock B ? _____

How much time has elapsed between Clock A and B ? _____

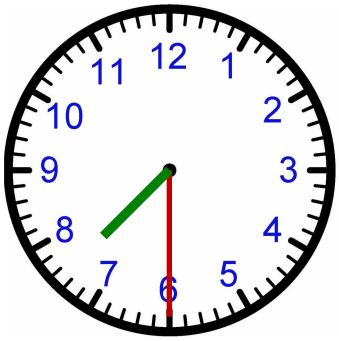

Clock A

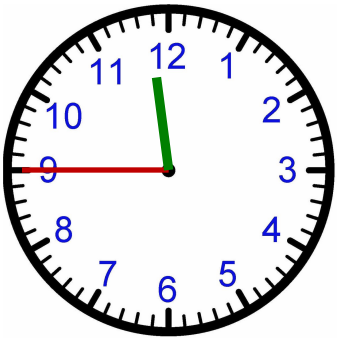

Clock B

What time is on Clock A ? _____

What time is on Clock B ? _____

How much time has elapsed between Clock A and B ? _____

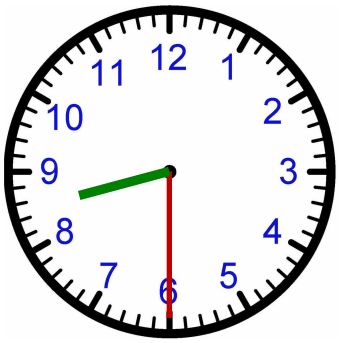

Clock A

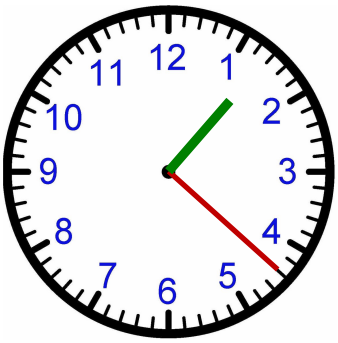

Clock B

What time is on Clock A ? _____

What time is on Clock B ? _____

How much time has elapsed between Clock A and B ? _____

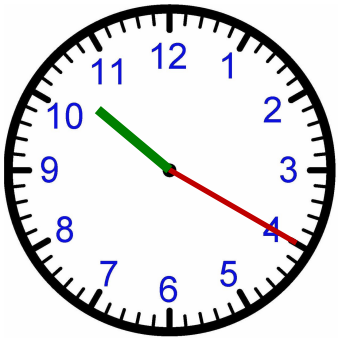

Clock A

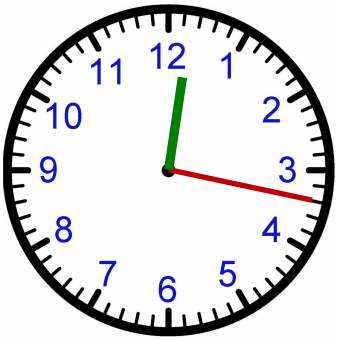

Clock B

What time is on Clock A ? _____

What time is on Clock B ? _____

How much time has elapsed between Clock A and B ? _____

Math-Aids.Com

Name : _____ Score : _____

Teacher : _____ Date : _____

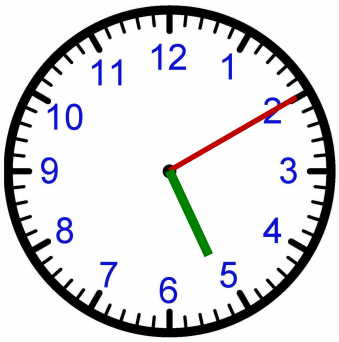

Clock A

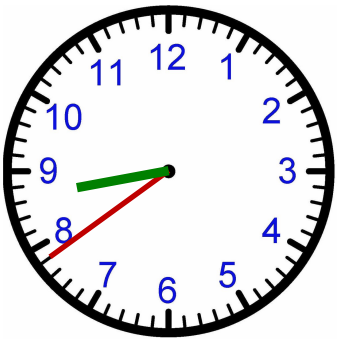

Clock B

What time is on Clock A ? 5:10

What time is on Clock B ? 8:39

How much time has elapsed between Clock A and B ? 3 hrs and 29 mins

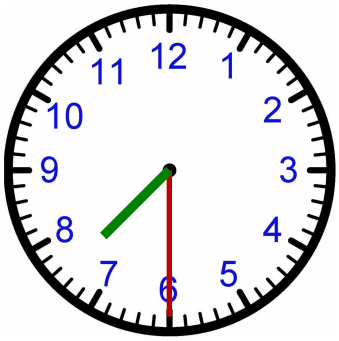

Clock A

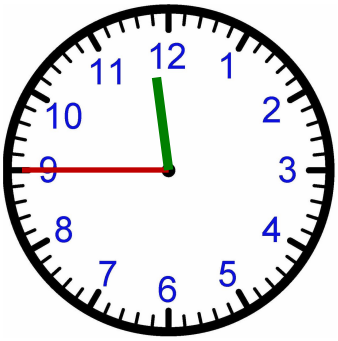

Clock B

What time is on Clock A ? 7:30

What time is on Clock B ? 11:45

How much time has elapsed between Clock A and B ? 4 hrs and 15 mins

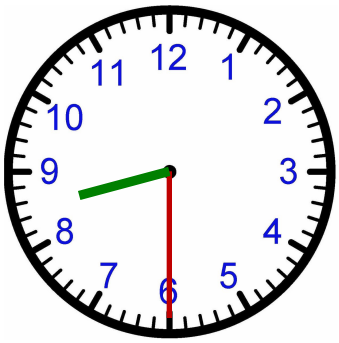

Clock A

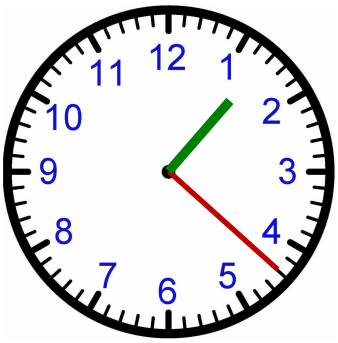

Clock B

What time is on Clock A ? 8:30

What time is on Clock B ? 1:22

How much time has elapsed between Clock A and B ? 4 hrs and 52 mins

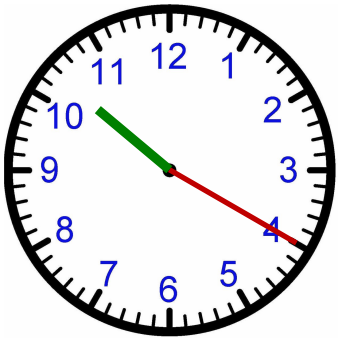

Clock A

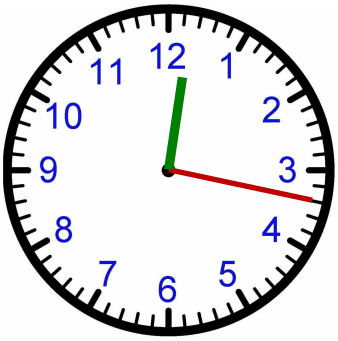

Clock B

What time is on Clock A ? 10:20

What time is on Clock B ? 12:17

How much time has elapsed between Clock A and B ? 1 hrs and 57 mins

Math-Aids.Com