Name: _____

# Elapsed Time

Complete the table by writing the time shown on the clocks and filling in the elapsed time.

| Start Time | End Time | Elapsed Time |
|---|---|---|
| 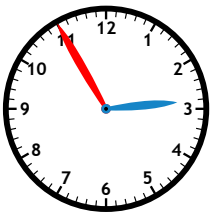 2:55 | 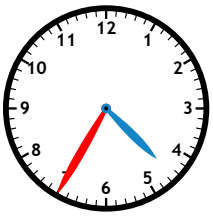 4:35 | 1 hour and 40 minutes |
| 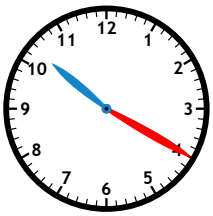 | 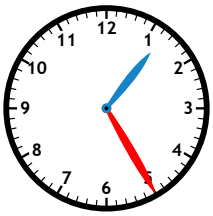 | |
| 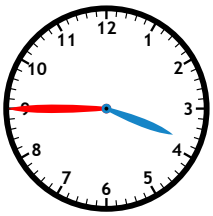 | 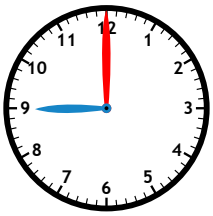 | |
| 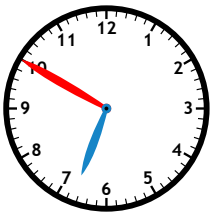 | 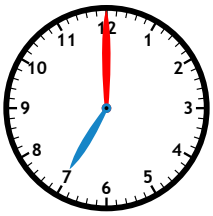 | |

ANSWER KEY

# Elapsed Time

Complete the table by writing the time shown on the clocks and filling in the elapsed time.

| Start Time | End Time | Elapsed Time |
|---|---|---|
| 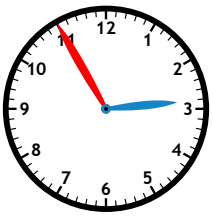 2:55 | 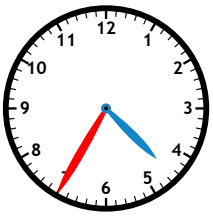 4:35 | 1 hour and 40 minutes |
| 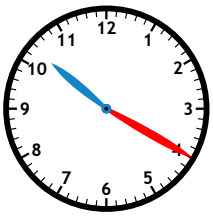 10:20 | 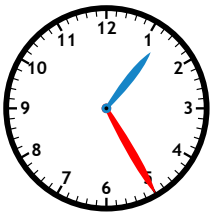 1:25 | 3 hours and 5 minutes |
| 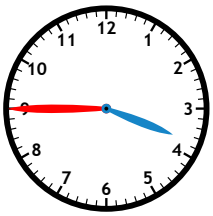 3:45 | 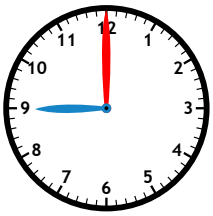 9:00 | 5 hours and 15 minutes |
| 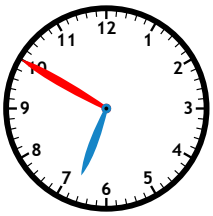 6:50 | 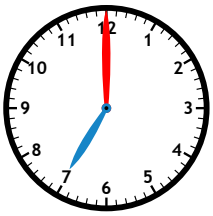 7:00 | 10 minutes |