Name : _____ Score : _____

Equivalent Fractions

Proper Fractions: S1

Write the equivalent proper fractions for the pie models in each problem.

1) 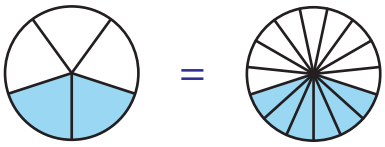 $\frac{2}{5} = \frac{6}{15}$

2) 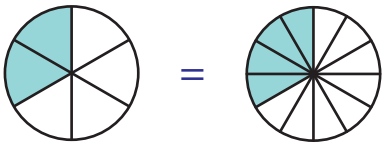 $\frac{\square}{\square} = \frac{\square}{\square}$

3) 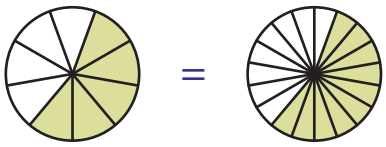 $\frac{\square}{\square} = \frac{\square}{\square}$

4) 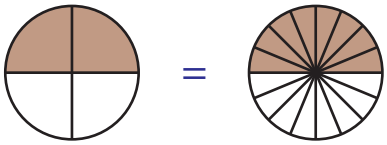 $\frac{\square}{\square} = \frac{\square}{\square}$

5) 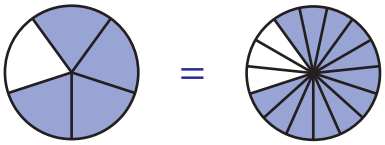 $\frac{\square}{\square} = \frac{\square}{\square}$

6) 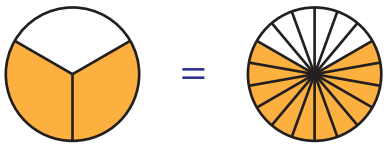 $\frac{\square}{\square} = \frac{\square}{\square}$

7) 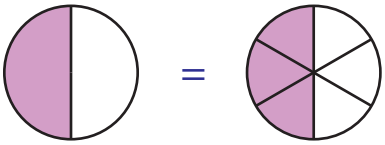 $\frac{\square}{\square} = \frac{\square}{\square}$

8) 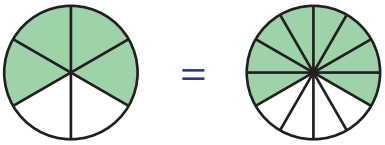 $\frac{\square}{\square} = \frac{\square}{\square}$

9) 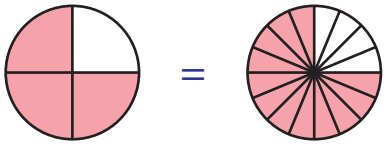 $\frac{\square}{\square} = \frac{\square}{\square}$

10) 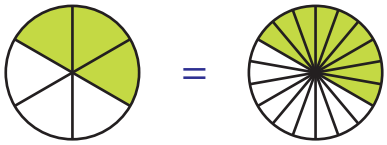 $\frac{\square}{\square} = \frac{\square}{\square}$

11) 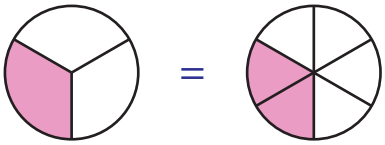 $\frac{\square}{\square} = \frac{\square}{\square}$

12) 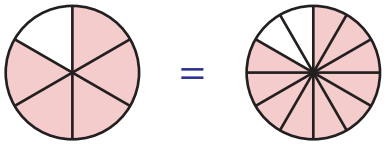 $\frac{\square}{\square} = \frac{\square}{\square}$

Name : _____ **Answer Key** Score : _____

Equivalent Fractions

Proper Fractions: S1

Write the equivalent proper fractions for the pie models in each problem.

1) 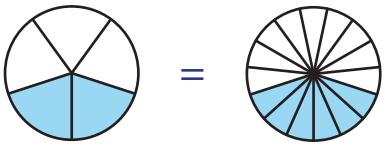 $\frac{2}{5} = \frac{6}{15}$

2) 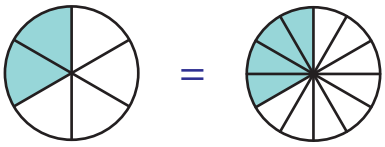 $\frac{2}{6} = \frac{4}{12}$

3) 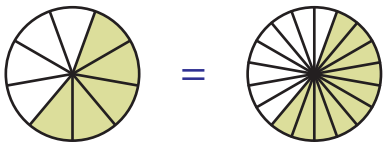 $\frac{5}{9} = \frac{10}{18}$

4) 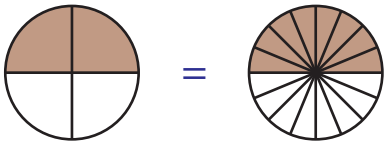 $\frac{2}{4} = \frac{8}{16}$

5) 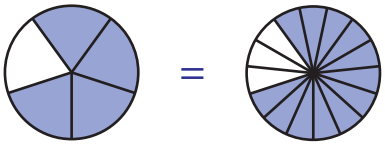 $\frac{4}{5} = \frac{12}{15}$

6) 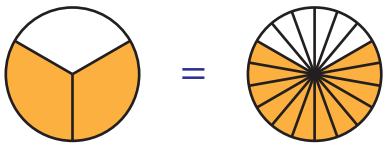 $\frac{2}{3} = \frac{12}{18}$

7) 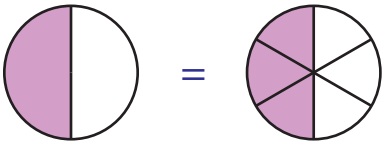 $\frac{1}{2} = \frac{3}{6}$

8) 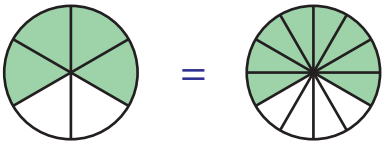 $\frac{4}{6} = \frac{8}{12}$

9) 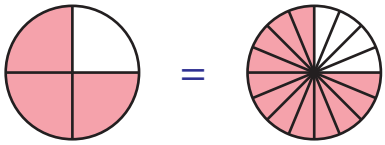 $\frac{3}{4} = \frac{12}{16}$

10) 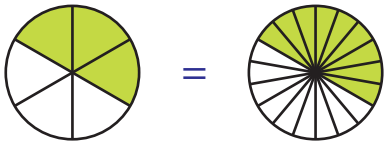 $\frac{3}{6} = \frac{9}{18}$

11) 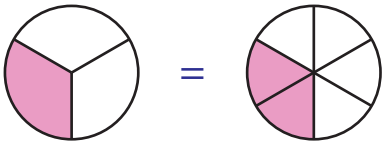 $\frac{1}{3} = \frac{2}{6}$

12) 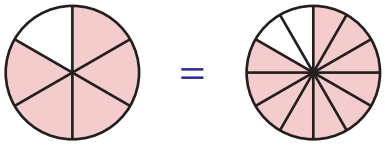 $\frac{5}{6} = \frac{10}{12}$