Name _____



# MY Homework

**Lesson 4**

**Hands On: Relate Division and Multiplication**

## Homework Helper

eHelp

Need help? connectED.mcgraw-hill.com

**Find 32 ÷ 4.**

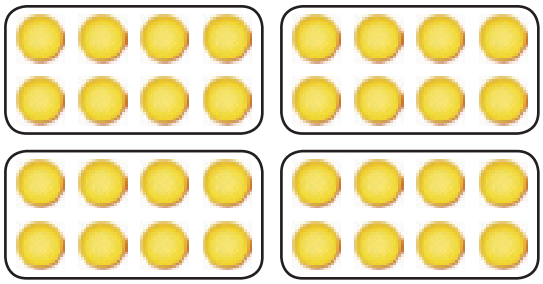

1 Model 32 counters divided into 4 equal groups. There are 8 counters in each group.

2 Write a division sentence.

| 32 | ÷ | 4 | = | 8 |
|---|---|---|---|---|
| dividend | | divisor | | quotient |

3 Write a multiplication sentence.

| 4 | × | 8 | = | 32 |
|---|---|---|---|---|
| number of groups | | number in each group | | number in all |

So, 32 ÷ 4 = 8.

## Practice

**Write a related division and multiplication sentence for each.**

**1.**

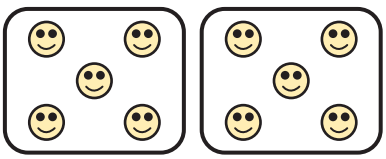

_____

**2.**

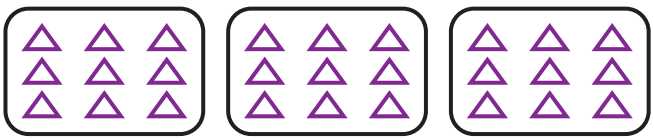

_____

Copyright © The McGraw-Hill Companies, Inc.

## Real World Problem Solving

**Draw a model to solve. Then write a division sentence.**

**3.** 42 students need to divide equally into 7 vans going to the museum. How many students will be in each van?

_____

**4.** Mathematical PRACTICE 4 **Model Math** Carla is giving out pencils to 30 students. The students are divided equally among 6 tables. How many pencils will Carla leave at each table?

_____

**5.** Mr. Rina has 7 glass figures. He will use 1 box to mail each glass figure to a customer. How many boxes does Mr. Rina need?

_____

My Drawing!

## Vocabulary Check

Vocab

**Use the vocabulary to label each number in the division sentence.**

quotient divisor dividend

**6.** _____ → 48 ÷ 8 = 6 ← **8.** _____

**7.** _____

Copyright © The McGraw-Hill Companies, Inc.