Name

Operations and Algebraic Thinking
3.OA.4, 3.OA.6, 3.OA.7

CCSS

MY Homework

Lesson 4

Hands On: Relate Division and Multiplication

Homework Helper

eHelp

Need help? connectED.mcgraw-hill.com

Find 32 ÷ 4.

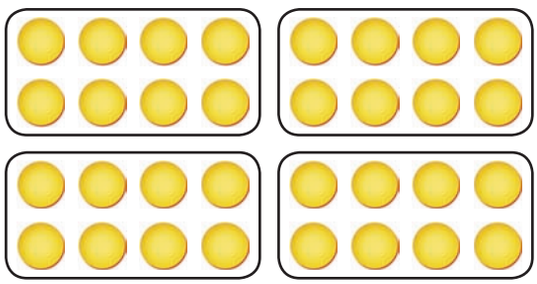

1 Model 32 counters divided into 4 equal groups. There are 8 counters in each group.

2 Write a division sentence.

32 ÷ 4 = 8

dividend divisor quotient

3 Write a multiplication sentence.

4 × 8 = 32

number of groups number in each group number in all

So, 32 ÷ 4 = 8.

Practice

Write a related division and multiplication sentence for each.

1.

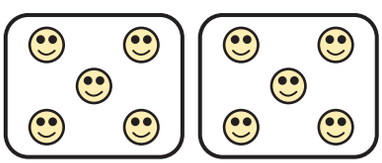

10 ÷ 2 = 5; 2 × 5 = 10

2.

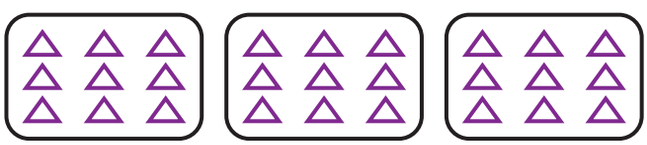

27 ÷ 3 = 9; 3 × 9 = 27

Copyright © The McGraw-Hill Companies, Inc.

Real World Problem Solving

Draw a model to solve. Then write a division sentence.

3. 42 students need to divide equally into 7 vans going to the museum. How many students will be in each van?

$42 \div 7 = 6$

4. Mathematical PRACTICE 4 **Model Math** Carla is giving out pencils to 30 students. The students are divided equally among 6 tables. How many pencils will Carla leave at each table?

$30 \div 6 = 5$

5. Mr. Rina has 7 glass figures. He will use 1 box to mail each glass figure to a customer. How many boxes does Mr. Rina need?

$7 \div 1 = 7$

My Drawing!

3. Students should draw 7 groups of 6.

4. Students should draw 6 groups of 5.

5. Students should draw 7 groups of 1.

Vocabulary Check

Vocab

Use the vocabulary to label each number in the division sentence.

quotient divisor dividend

6. dividend → 48 ÷ 8 = 6 ← **8.** quotient

7. divisor

Copyright © The McGraw-Hill Companies, Inc.