Name: _____

Perimeter of a Polygon

Find the perimeter of each shape by adding the lengths of each side.

a.

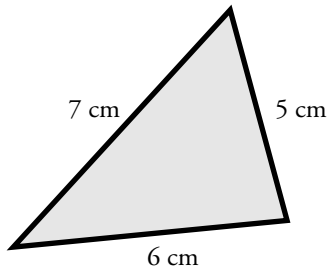

_____

b.

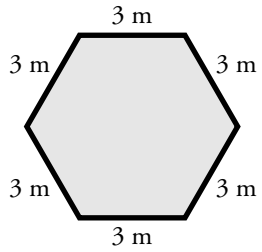

_____

c.

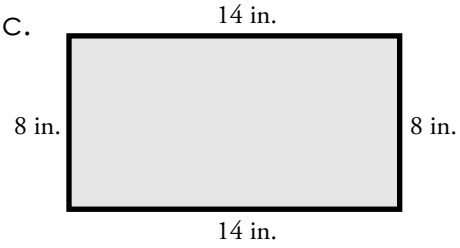

_____

d.

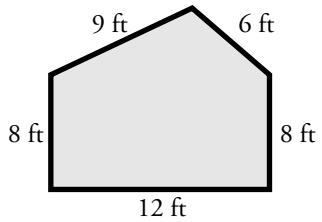

_____

e.

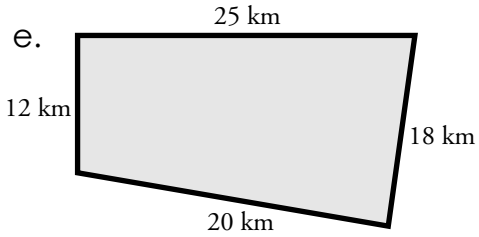

_____

f.

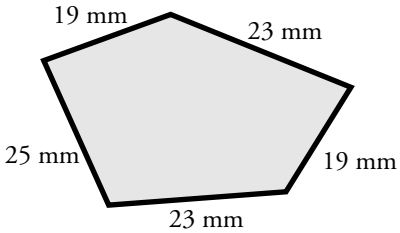

_____

g.

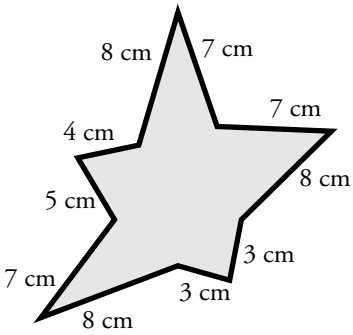

_____

h.

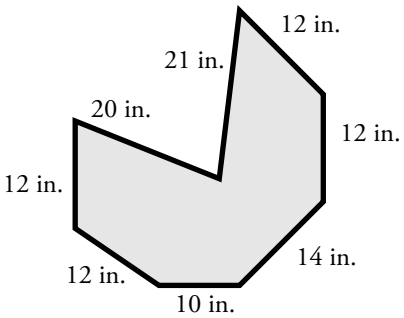

_____

i.

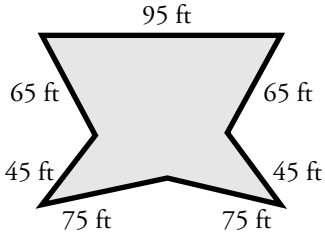

_____

Challenge: Draw a square with a perimeter of 180 yards.
Label the lengths of each side.

ANSWER KEY

Perimeter of a Polygon

Find the perimeter of each shape by adding the lengths of each side.

a.

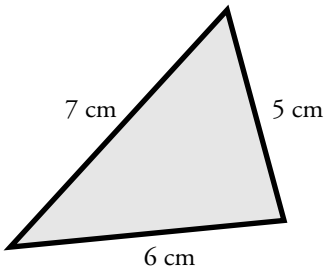

18 cm

b.

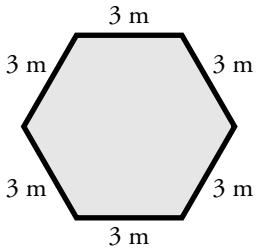

18 m

c.

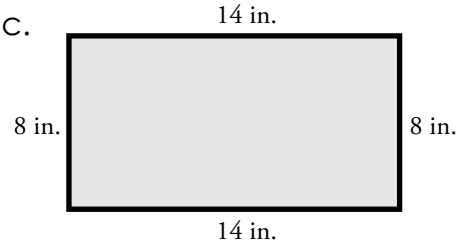

44 in.

d.

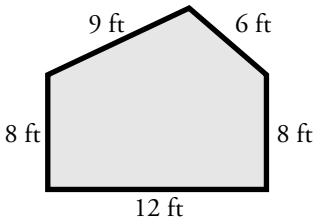

43 ft

e.

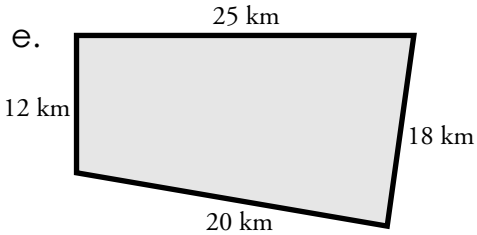

75 km

f.

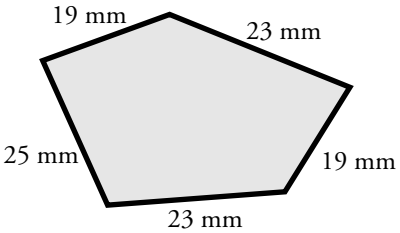

109 mm

g.

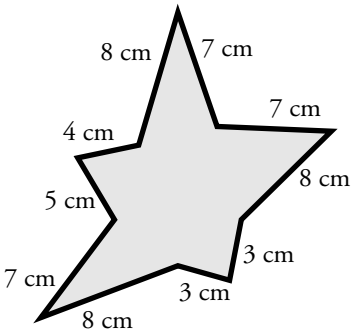

60 cm

h.

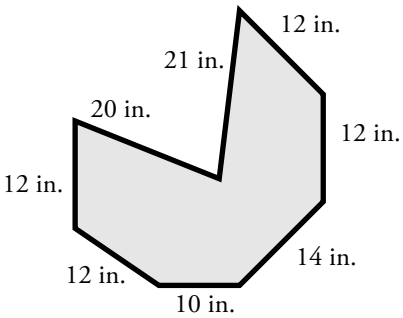

113 in.

i.

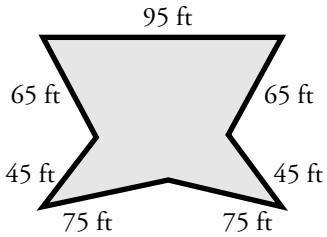

465 ft.

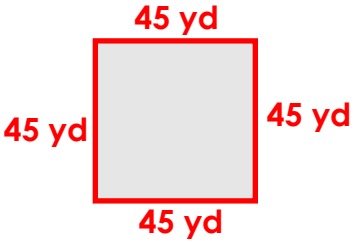

Challenge: Draw a square with a perimeter of 180 yards.
Label the lengths of each side.