Name: _____

Fraction Shapes

Write the fraction for the shaded area of each shape.

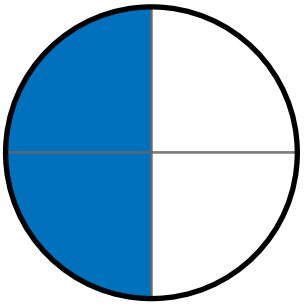

_____

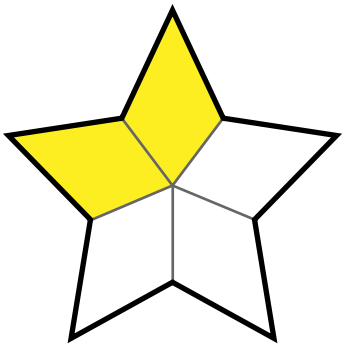

_____

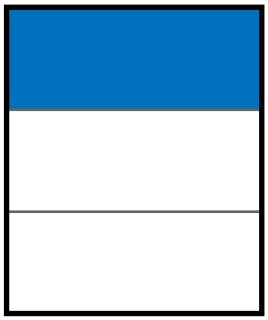

_____

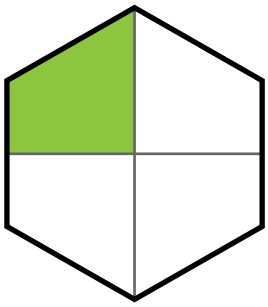

_____

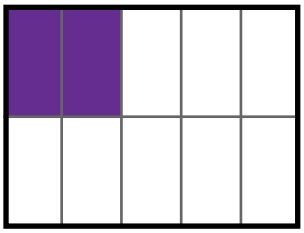

_____

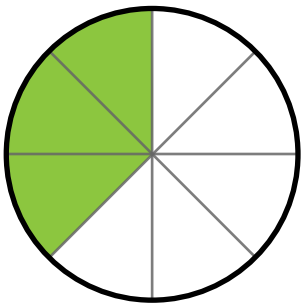

_____

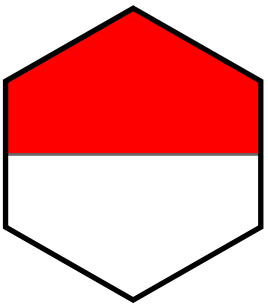

_____

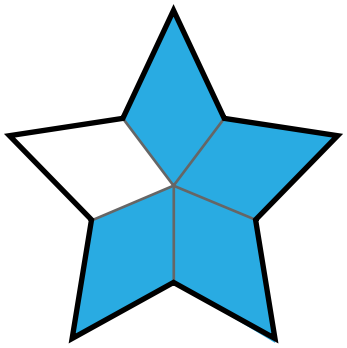

_____

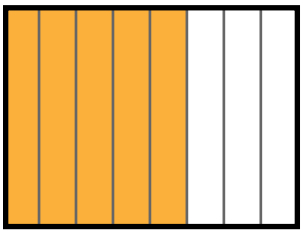

_____

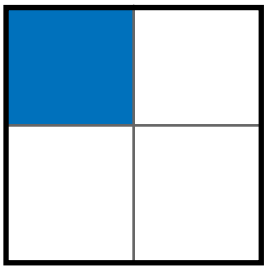

_____

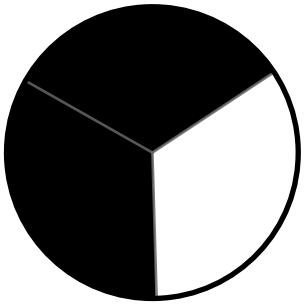

_____

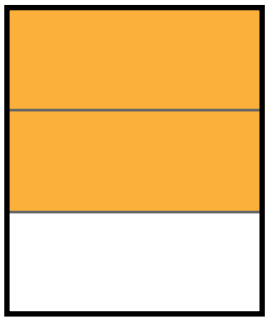

_____

ANSWER KEY

Fraction Shapes

Write the fraction for the shaded area of each shape.

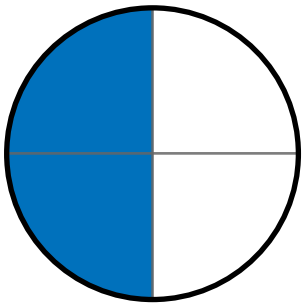

$\frac{1}{2}$

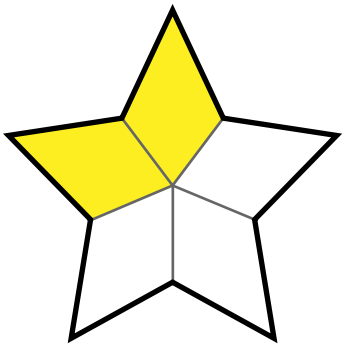

$\frac{2}{5}$

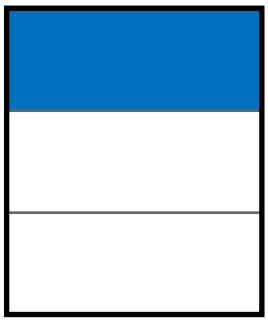

$\frac{1}{3}$

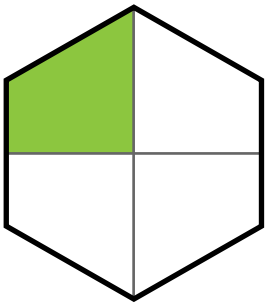

$\frac{1}{4}$

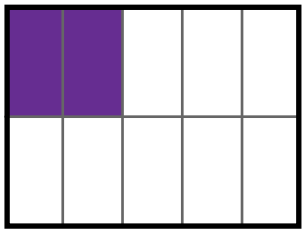

$\frac{1}{5}$

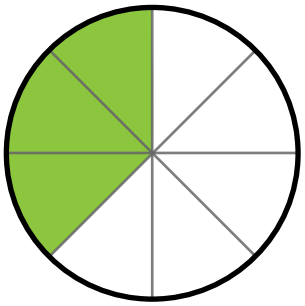

$\frac{3}{8}$

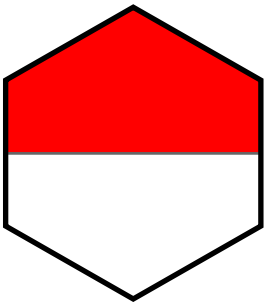

$\frac{1}{2}$

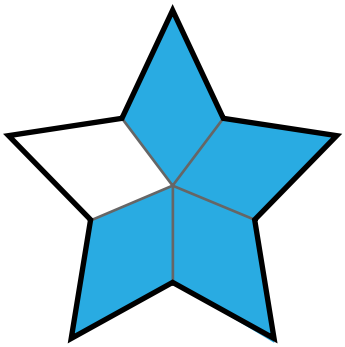

$\frac{4}{5}$

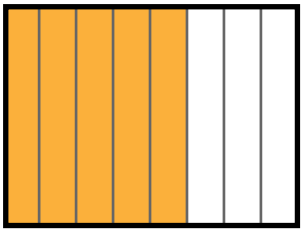

$\frac{5}{8}$

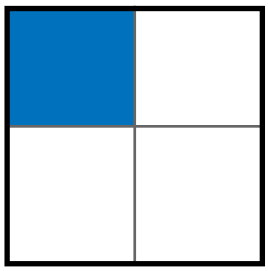

$\frac{1}{4}$

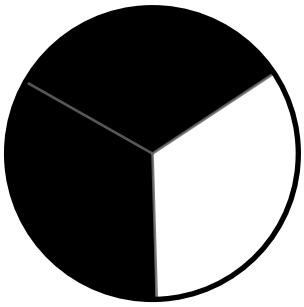

$\frac{2}{3}$

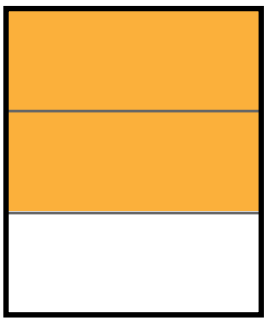

$\frac{2}{3}$