Name: _____

Elapsed Time

Complete the table by writing the time shown on the clocks and filling in the elapsed time.

Start Time	End Time	Elapsed Time
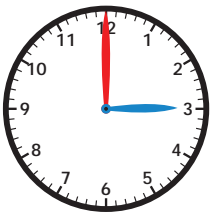 3:00	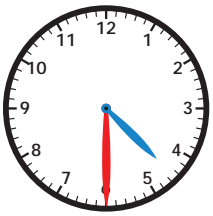 4:30	1 hour and 30 minutes
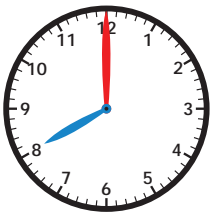	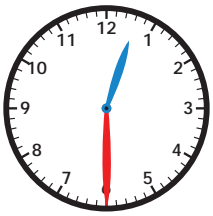	
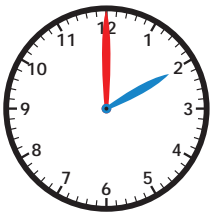	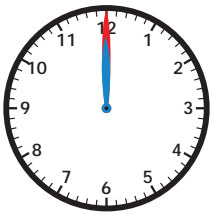	
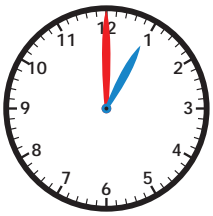	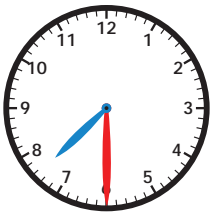	

ANSWER KEY

Elapsed Time

Complete the table by writing the time shown on the clocks and filling in the elapsed time.

Start Time	End Time	Elapsed Time
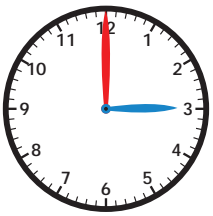 3:00	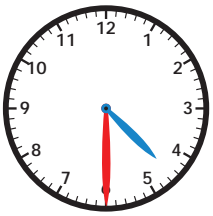 4:30	1 hour and 30 minutes
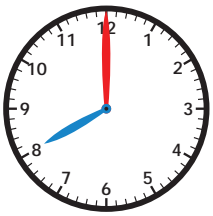 8:00	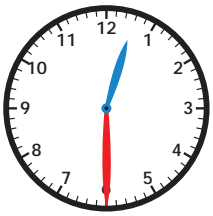 12:30	4 hours and 30 minutes
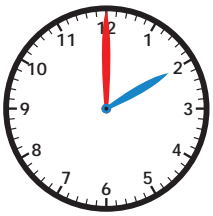 2:00	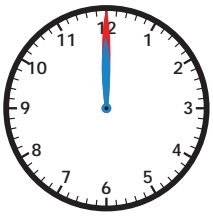 12:00	10 hours
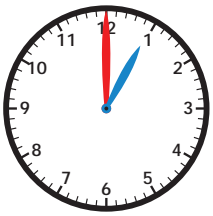 1:00	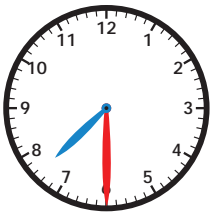 7:30	6 hours and 30 minutes