Name : _____ Score : _____

Teacher : _____ Date : _____

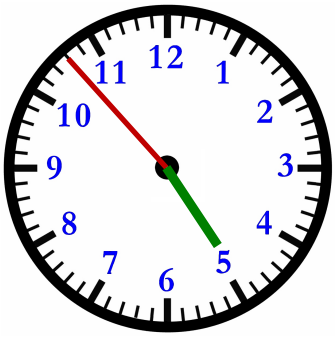

Clock A

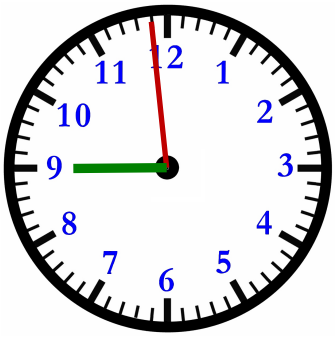

Clock B

What time is on Clock A ? _____

What time is on Clock B ? _____

How much time has elapsed between Clock A and B ? _____

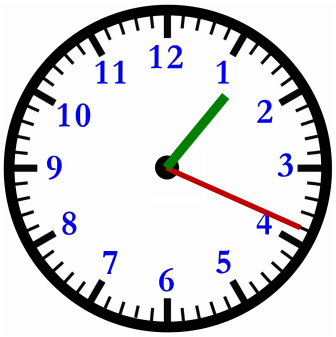

Clock A

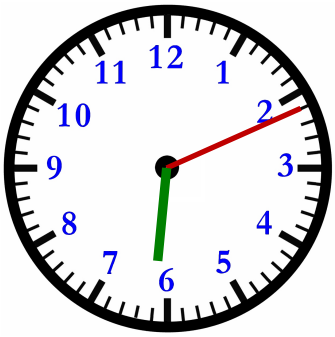

Clock B

What time is on Clock A ? _____

What time is on Clock B ? _____

How much time has elapsed between Clock A and B ? _____

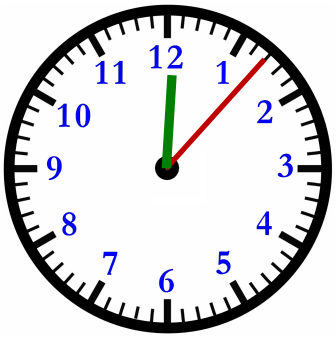

Clock A

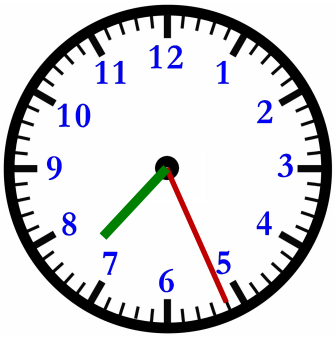

Clock B

What time is on Clock A ? _____

What time is on Clock B ? _____

How much time has elapsed between Clock A and B ? _____

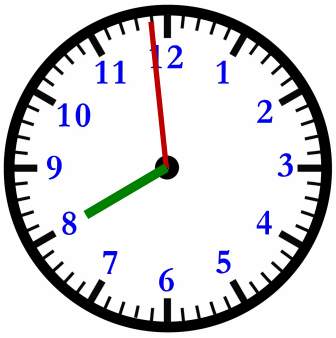

Clock A

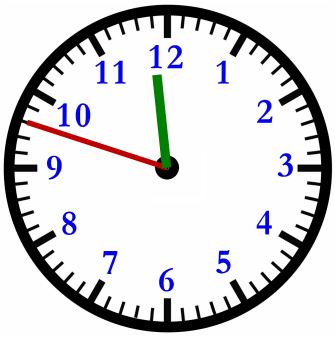

Clock B

What time is on Clock A ? _____

What time is on Clock B ? _____

How much time has elapsed between Clock A and B ? _____

Math-Aids.Com

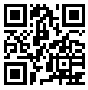

Name : _____ Score : _____

Teacher : _____ Date : _____

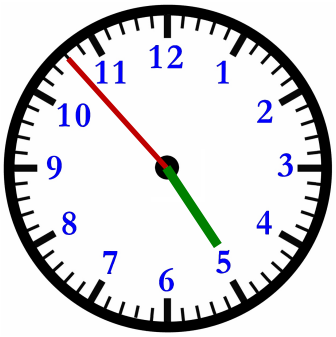
Clock A

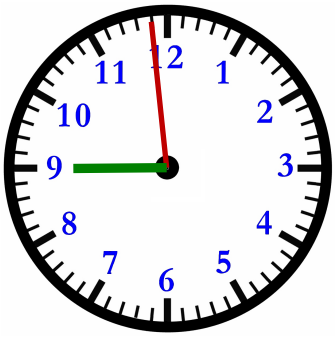
Clock B

What time is on Clock A ? 4:53

What time is on Clock B ? 8:59

How much time has elapsed between Clock A and B ? 4 hrs and 6 mins

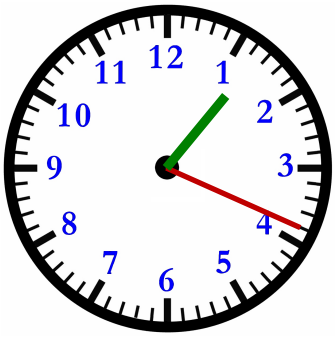
Clock A

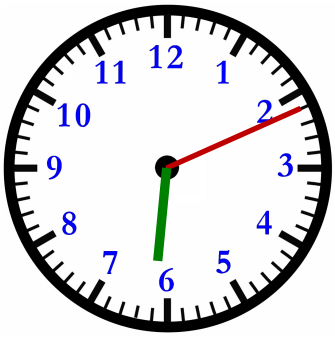
Clock B

What time is on Clock A ? 1:19

What time is on Clock B ? 6:11

How much time has elapsed between Clock A and B ? 4 hrs and 52 mins

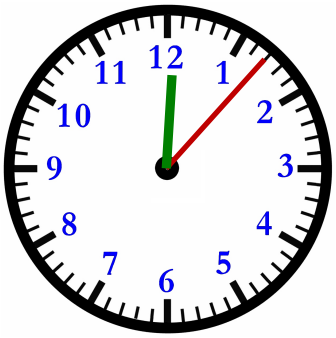
Clock A

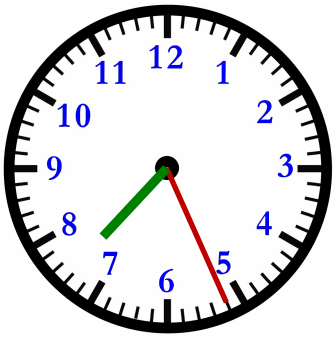
Clock B

What time is on Clock A ? 12:07

What time is on Clock B ? 7:26

How much time has elapsed between Clock A and B ? 7 hrs and 19 mins

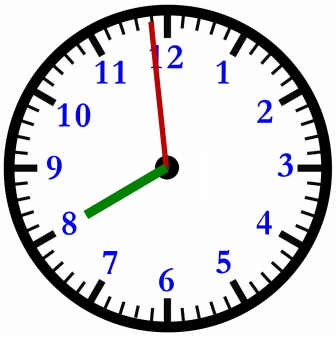
Clock A

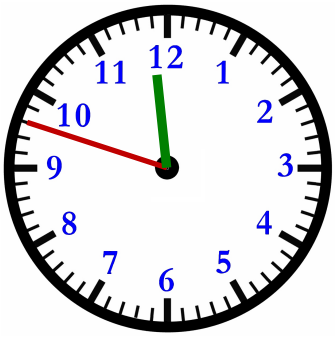
Clock B

What time is on Clock A ? 7:59

What time is on Clock B ? 11:48

How much time has elapsed between Clock A and B ? 3 hrs and 49 mins

Math-Aids.Com