Name .....

Operations and Algebraic Thinking
1.OA.5, 1.OA.6

CCSS

# My Homework

Lesson 2
Count On Using Pennies

## Homework Helper

eHelp

Need help? connectED.mcgraw-hill.com

You can count on by ones to add pennies.

**Helpful Hint**

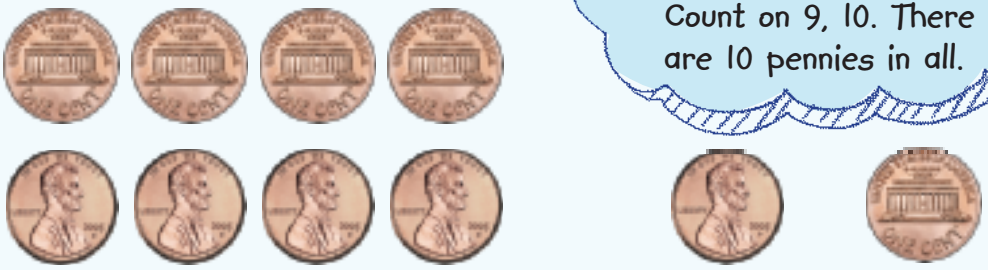

There are 8 pennies. Count on 9, 10. There are 10 pennies in all.

8¢, 9¢, 10¢

## Practice

**Count the group of pennies. Then count on to add.**

1.

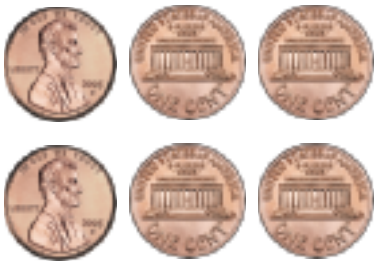

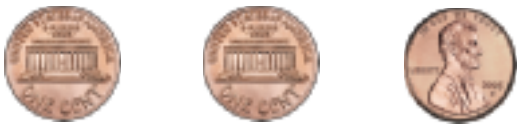

6¢,

Count on 3.

_____¢, _____¢, _____¢

Copyright © The McGraw-Hill Companies, Inc. United States coin images from the United States Mint

## Count the group of pennies. Then count on to add.

**2.**

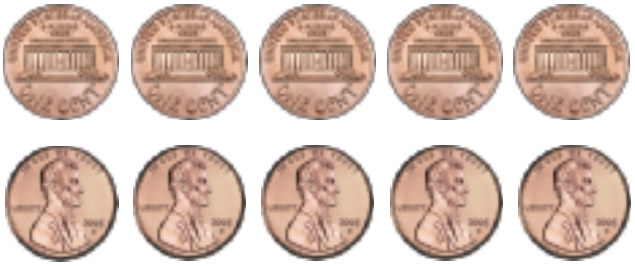

Count on 1.

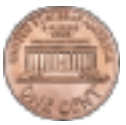

10¢, _____¢

**3.**

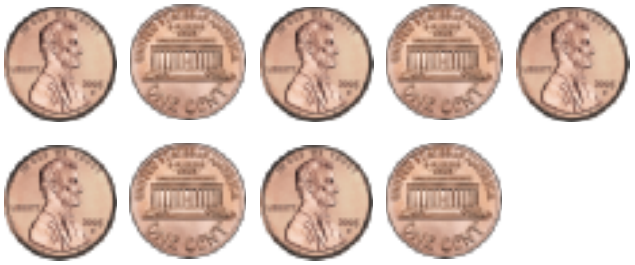

Count on 3.

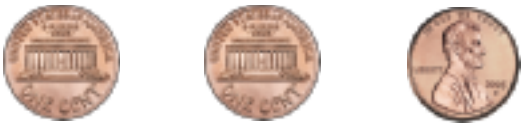

9¢, _____¢, _____¢, _____¢

## Test Practice

**4.**

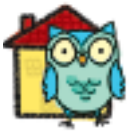

Kylie has 7 pennies. She is given 3 more pennies. How many pennies does Kylie have in all?

9 pennies ○ 10 pennies ○ 11 pennies ○ 12 pennies ○

Copyright © The McGraw-Hill Companies, Inc. United States coin images from the United States Mint

**Math at Home** Give your child 10 pennies. Provide your child with 2 more pennies. Ask him or her to count on by 2 using those pennies. Have your child tell you how many pennies he or she has in all.