Name .....

My Homework

Lesson 2

Use a Number Line to Subtract

Homework Helper

eHelp

Need help? connectED.mcgraw-hill.com

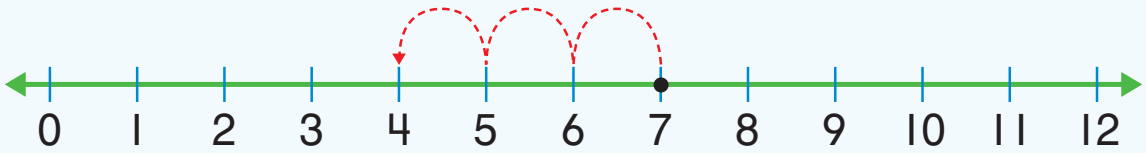

Use the number line to help you subtract.

$7 - 3 = 4$

Practice

Use the number line to subtract. Show your work. Write the difference.

1.

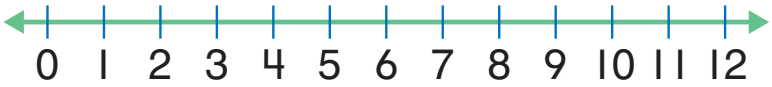

$10 - 3 =$ _____

2.

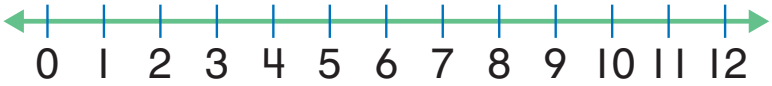

$6 - 2 =$ _____

3.

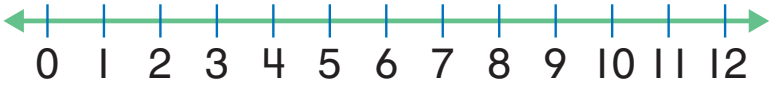

$12 - 3 =$ _____

4.

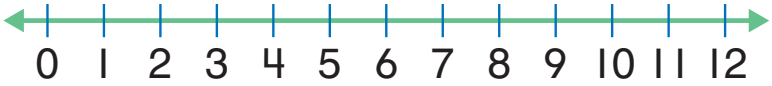

$5 - 2 =$ _____

Copyright © The McGraw-Hill Companies, Inc.

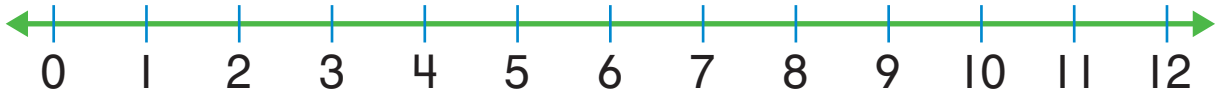

Use the number line to help you subtract. Write the difference.

5. 11 − 2 = _____

6. 6 − 1 = _____

7. 9 − 3 = _____

8. 12 − 1 = _____

9. 6 − 1 = _____

10. 7 − 3 = _____

11. 8 − 2 = _____

12.

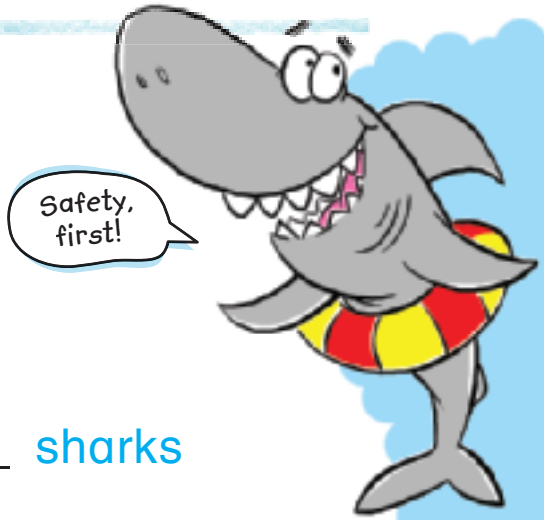

There are 10 sharks swimming. 2 of the sharks swim away. How many sharks are still swimming?

_____ sharks

Test Practice

13.

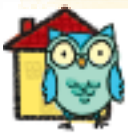

10 − 3 = _____

0 ○ 3 ○ 7 ○ 8 ○

Math at Home Have your child show 11 − 3 using a number line. Have him or her explain how they are using the number line as they subtract.

Copyright © The McGraw-Hill Companies, Inc.