Name .....

My Homework

Lesson 4

Combine Three-Dimensional Shapes

Homework Helper

eHelp

Need help? connectED.mcgraw-hill.com

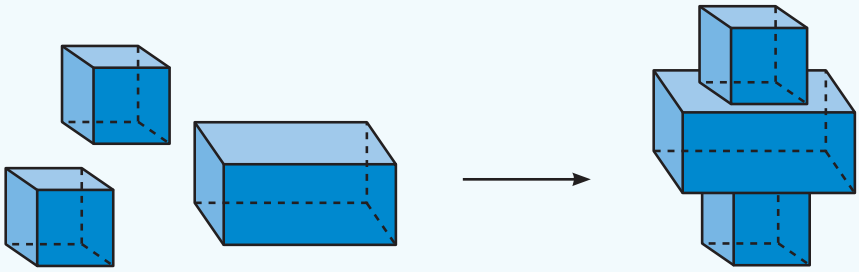

You can put together three-dimensional shapes to make other composite shapes.

Practice

Circle the shapes used to make each composite shape.

1.

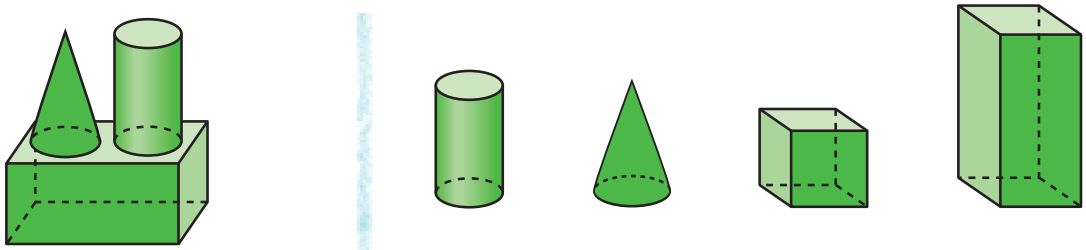

2.

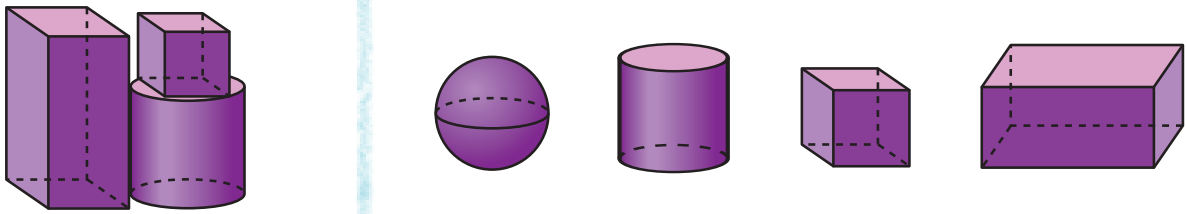

Copyright © The McGraw-Hill Companies, Inc.

Circle the shape that is not used to make each composite shape shown.

3.

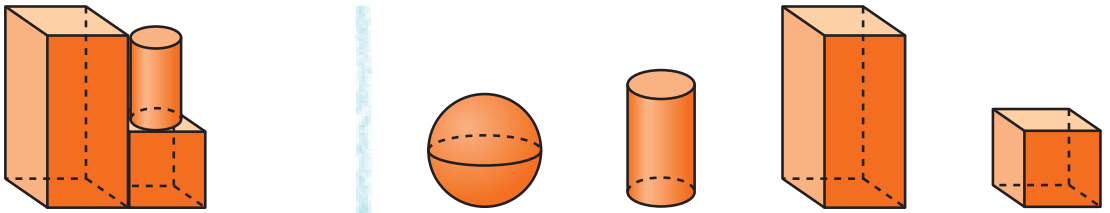

4.

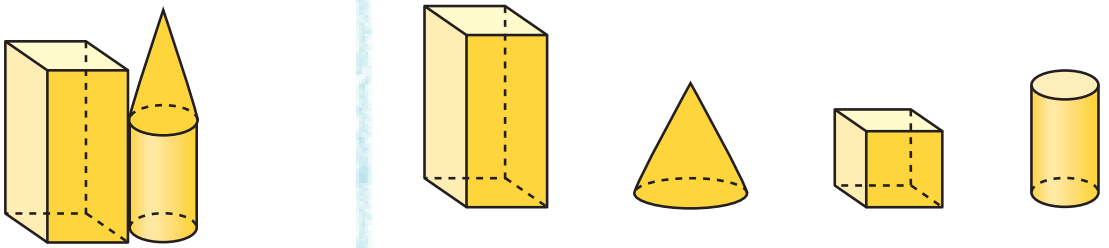

5.

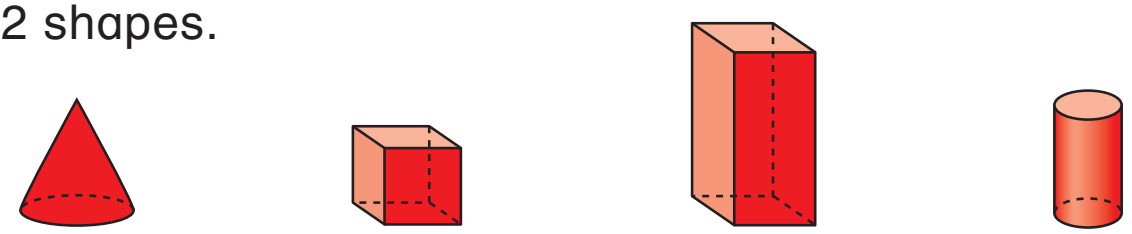

I am made up of 2 three-dimensional shapes. One of my shapes has 1 face. The other shape has 2 faces. Circle the 2 shapes.

Test Practice

6. How many faces do a cube and cylinder have in all?

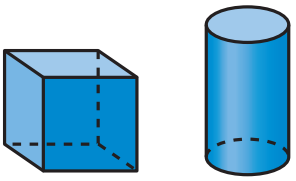

2 ○ 4 ○ 6 ○ 8 ○

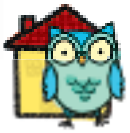

Math at Home Have your child find different three-dimensional objects in your house. Have them build new composite shapes with these objects. Have them tell you which shapes they used to create the new composite shapes.

Copyright © The McGraw-Hill Companies, Inc.