Name

Measurement and Data

3.MD.5, 3.MD.5a, 3.MD.5b, 3.MD.6, 3.MD.7, 3.MD.7a, 3.MD.7b

CCSS

MY Homework

Lesson 5

Hands On: Tile Rectangles to Find Area

Homework Helper

eHelp

Need help? connectED.mcgraw-hill.com

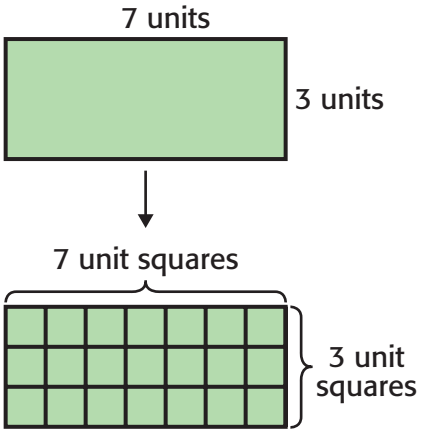

Find the area of the rectangle at the right by tiling it.

1 Tile the rectangle by separating the rectangle into unit squares. Draw unit squares so the length of the rectangle is 7 unit squares and the width is 3 unit squares.

2 Count the total number of unit squares.

There are 21 unit squares.

So, the area of the rectangle is 21 square units.

Tiling the rectangle results in an array.
The array has 3 rows and 7 columns.
Find 3×7. $3 \times 7 = 21$

The product of 3×7 and the total number of unit squares tiled in the rectangle are the same.

Practice

Tile each rectangle to find its area. Draw unit squares on each rectangle.

1.

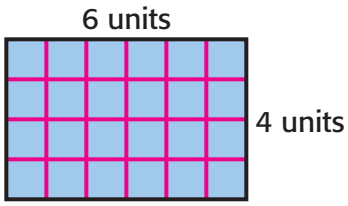

The area is 24 square units.

2.

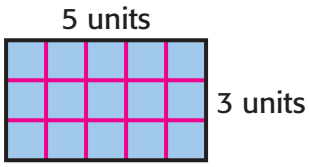

The area is 15 square units.

Copyright © The McGraw-Hill Companies, Inc.

Algebra **Find the area of each rectangle without tiling it. Write a multiplication equation.** **Sample equations shown.**

3.

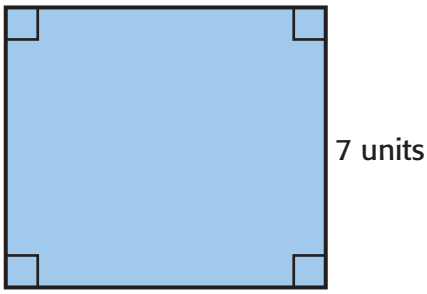

56 square units; $8 \times 7 = 56$

4.

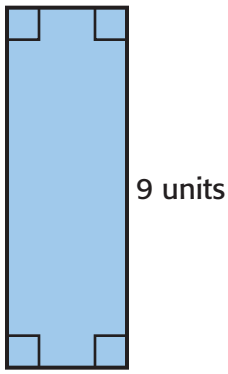

27 square units; $3 \times 9 = 27$

Real World Problem Solving

Algebra **Write a multiplication equation to solve Exercises 5 and 6.**

5. A piece of poster board is in the shape of a rectangle. The length of the poster board is 2 feet and the width is one foot. What is the area of the piece of poster board?

2 square feet; $2 \times 1 = 2$

6. Mathematical PRACTICE 4 **Model Math** A rectangular garden has a length of 8 meters and a width of 5 meters. What is the area of the garden?

40 square meters; $8 \times 5 = 40$

7. Circle the number sentence that correctly represents the area of a rectangle, in square inches, with a length of 4 inches and a width of 10 inches.

$4 + 10 = 14$ $\quad$ $4 \times 10 = 40$ $\quad$ $4 + 10 + 4 + 10 = 28$

My Work!

Copyright © The McGraw-Hill Companies, Inc.