Name

MY Homework

Lesson 1
Hands On: Find Perimeter

Homework Helper

eHelp Need help? connectED.mcgraw-hill.com

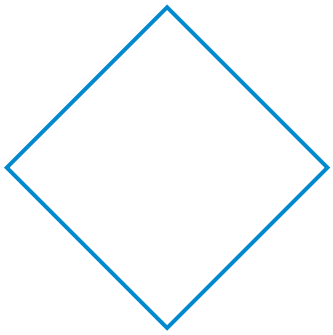

Use a centimeter ruler to measure the perimeter of the figure at the right to the nearest centimeter.

Measure the length of each side.

To the nearest centimeter, the length of each side is 3 centimeters.

Add the side lengths.

$3 + 3 + 3 + 3 = 12$

So, the perimeter of the figure is 12 centimeters.

Practice Sample estimates: 1, 2

Estimate the perimeter of each figure in centimeters. Then measure the perimeter to the nearest centimeter.

1.

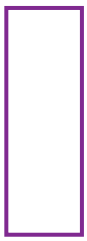

Estimate: 10 centimeters

Actual: 8 centimeters

2.

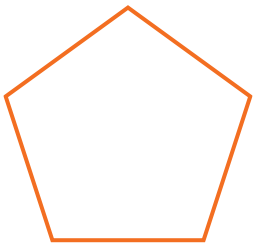

Estimate: 10 centimeters

Actual: 10 centimeters

Copyright © The McGraw-Hill Companies, Inc.

Estimate the perimeter of each figure in inches. Then use an inch ruler to measure the perimeter to the nearest inch.

Sample estimates: 3, 4

3.

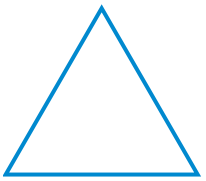

Estimate: 3 inches

Actual: 3 inches

4.

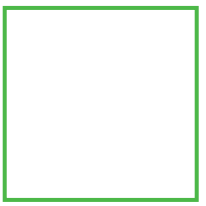

Estimate: 4 inches

Actual: 4 inches

Real World Problem Solving

5.

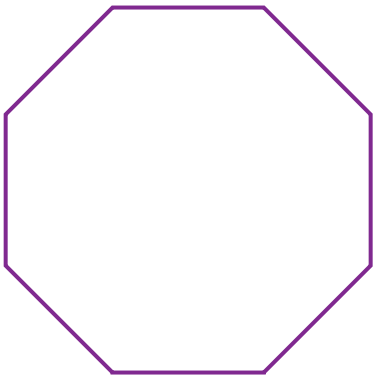

Mathematical PRACTICE 1 **Make Sense of Problems** Gina used a centimeter ruler to measure the perimeter of the figure at the right. Which estimate is closest to the actual perimeter, 8 centimeters or 16 centimeters?

16 cm

6. Mathematical PRACTICE 6 **Be Precise** Allison used an inch ruler to measure the perimeter of the figure above. Circle the measure that represents the best estimate of the perimeter to the nearest inch.

2 inches 8 inches 12 inches 16 inches

Vocabulary Check

7. Complete the sentence below with the correct vocabulary word.

perimeter array

Perimeter is the distance around a figure, or shape.

Copyright © The McGraw-Hill Companies, Inc.