Name: _____ Time to the Nearest Minute

Telling Time

To the Nearest Minute

Draw hands on each clock face to show the given time.
Be sure the hour hands are shorter than the minute hands.

a.

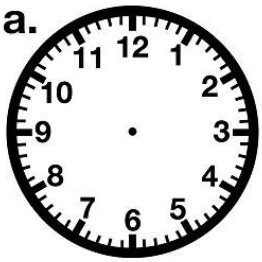

6:18

b.

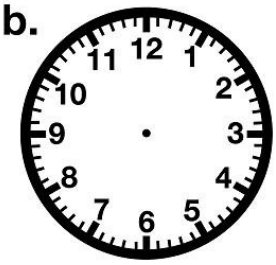

3:21

c.

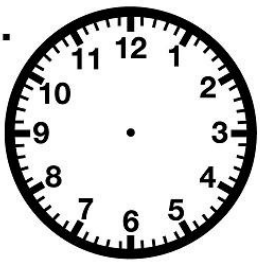

11:09

d.

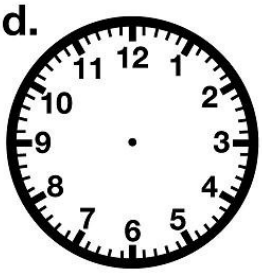

8:48

e.

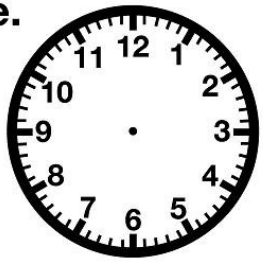

5:33

f.

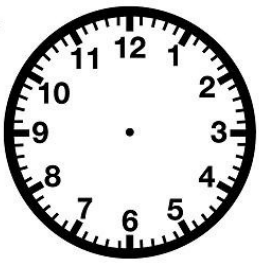

7:12

g.

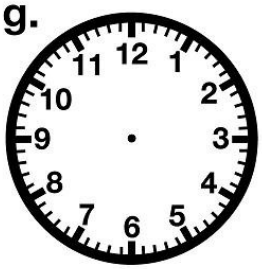

1:59

h.

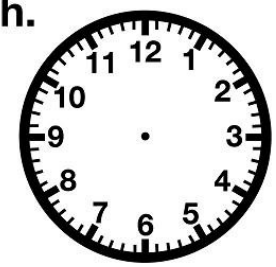

1:07

i.

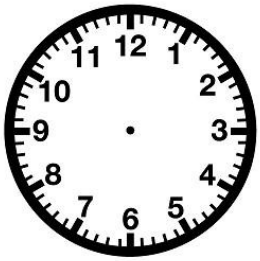

9:44